Diagonales de un Polígono

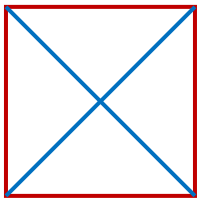

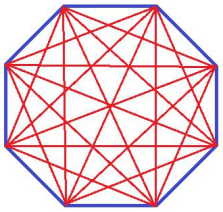

Una diagonal de un polígono es un segmento que une dos vértices no consecutivos
Nota: en un triángulo no se pueden trazar las diagonales.

Número de diagonales de un polígono.

$$D = \frac{n(n-3)}{2}$$

n = Representa el número de lados.

Ejemplo 1.

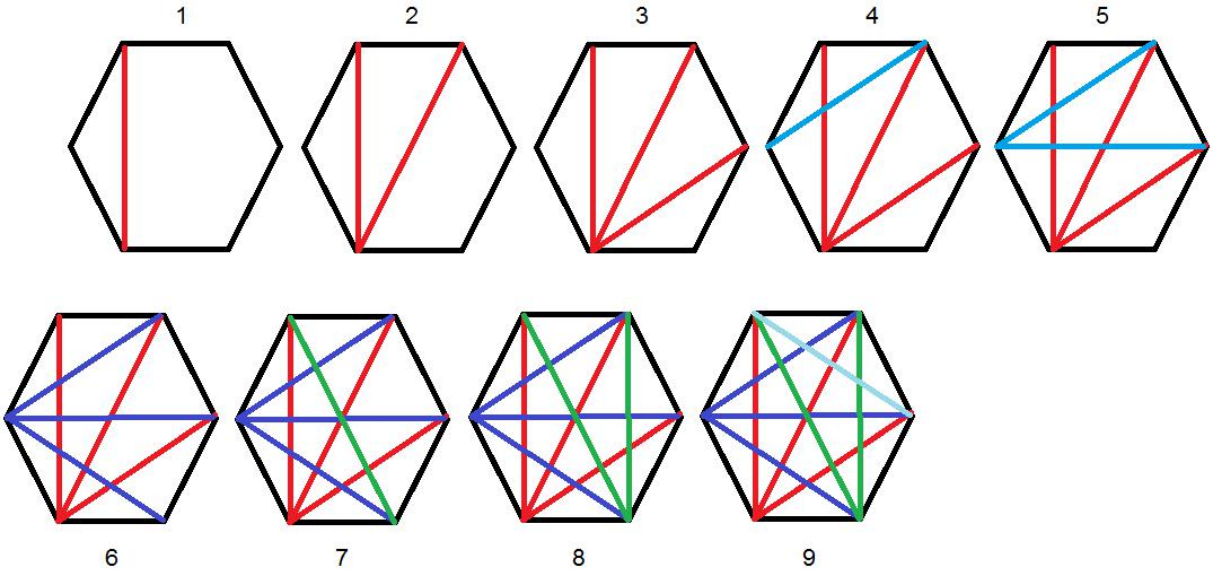

¿Cuántas diagonales tiene un hexágono?

$$D = \frac{6(6-3)}{2} = \frac{6(3)}{2} = \frac{18}{2} = 9$$

Ejemplo 2. ¿Cuántas diagonales tiene un octágono?

$$D = \frac{8(8-3)}{2} = \frac{8(5)}{2} = \frac{40}{2} = 20$$

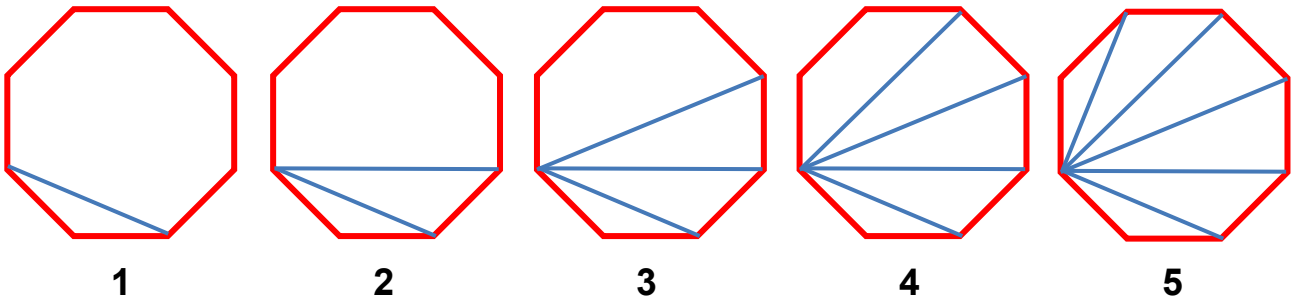

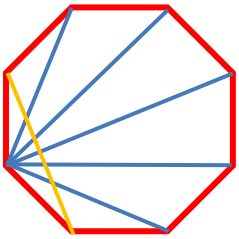

6

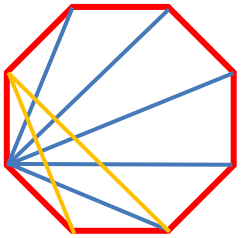

7

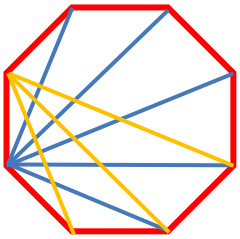

8

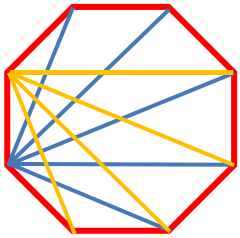

9

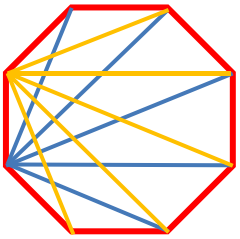

10

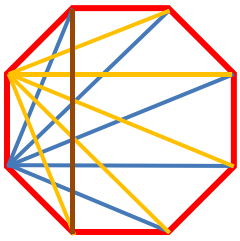

11

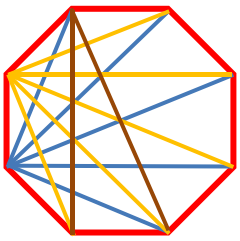

12

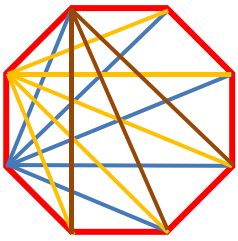

13

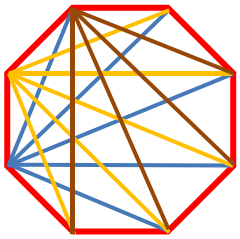

14

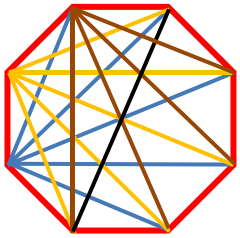

15

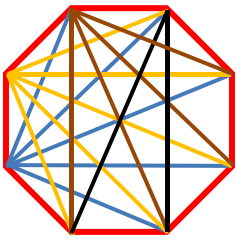

16

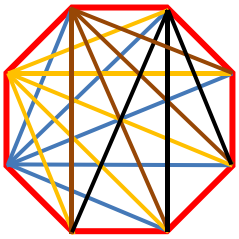

17

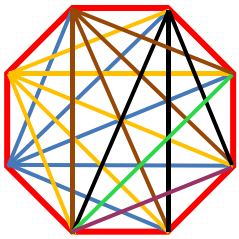

18

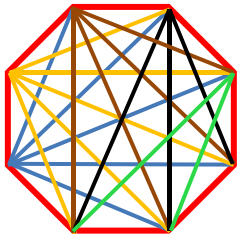

19

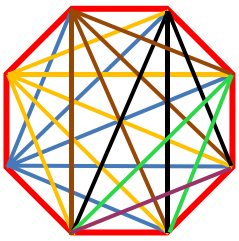

20